SNS COLLEGE OF ENGINEERING

AN AUTONOMOUS INSTITUTION

Academic Year 2023 – 2024(Even semester)

PUZZLES

1.

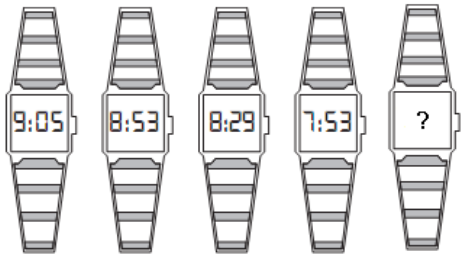

What time should last watch show?

ANS: 7.05

2.

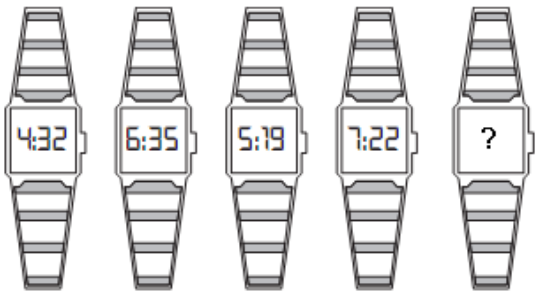

What time should last watch show?

ANS: 6.06

3.

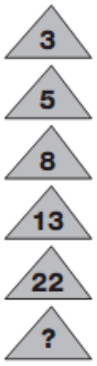

Which number replaces the question mark?

ANS: 39

4.

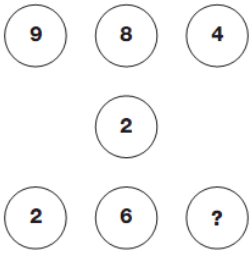

Which number replaces the question mark?

ANS: 7

5.

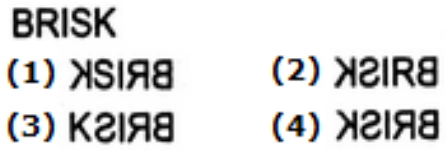

Choose the alternative which is closely resembles the mirror image of the given combination.

ANS : 4

6.

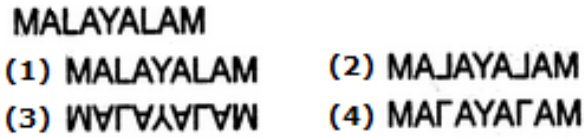

Choose the alternative which is closely resembles the mirror image of the given combination.

ANS: 2

7.

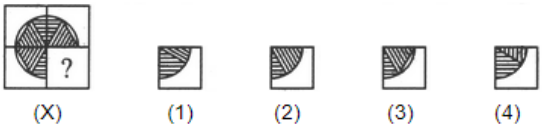

Identify the figure that completes the pattern

ANS: 3

8.

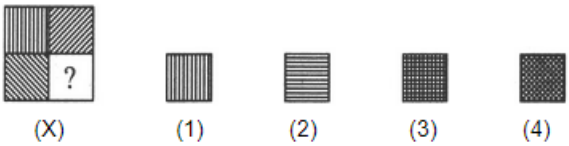

Identify the figure that completes the pattern

ANS: 2

9.

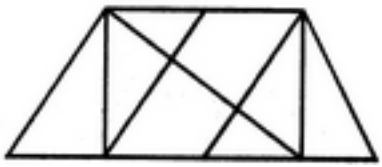

Find the number of triangles in the given figure.

ANS: 14

10.

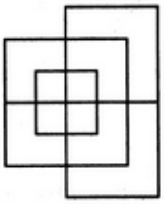

Find the minimum number of straight lines required to make the given figure.

ANS: 13

11.

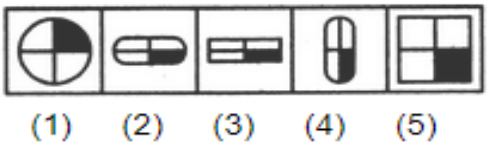

Choose the figure which is different from the rest.

ANS : 1

12.

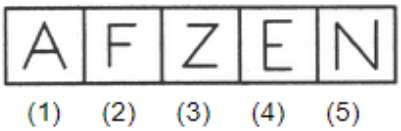

Choose the figure which is different from the rest.

ANS: 4

13.Find out the unmatched. ZOA, YPB, XQC, WDR.

Ans: WDR

14.Find out the unmatched AZL, CYN, EPV, FTR

Ans: EPV

15.

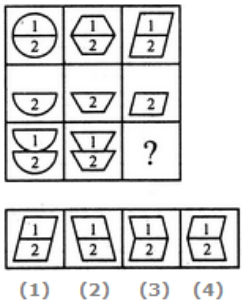

Select a suitable figure from the four alternatives that would complete the figure

Ans: 3

16.

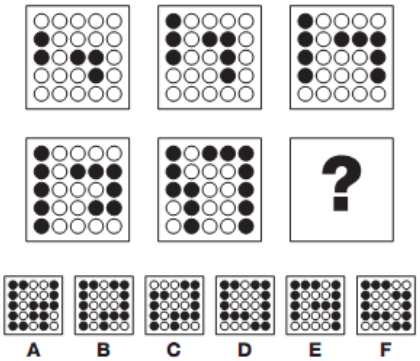

Which grid replaces the question mark?

Ans: A

17. 19, 26, 33, 46, 59, 74, 91 find the odd man out?

ANS: 33

18. 1, 3, 10, 21, 64, 129, 356, 777

ANS: 356

19. 6, 12, 48, 100, 384, 768, 3072

ANS:100

2040960, 10240, 2560, 640, 200, 40, 10

ANS:200